Name: _____ Date: _____

Piano Worksheet

LESSON 4 | Play EDCD

Watch the lesson before completing this worksheet.

After completing your lesson, try to draw the notes of the piano pattern you learned.

DRAW THE NOTES

FIRST MEASURE

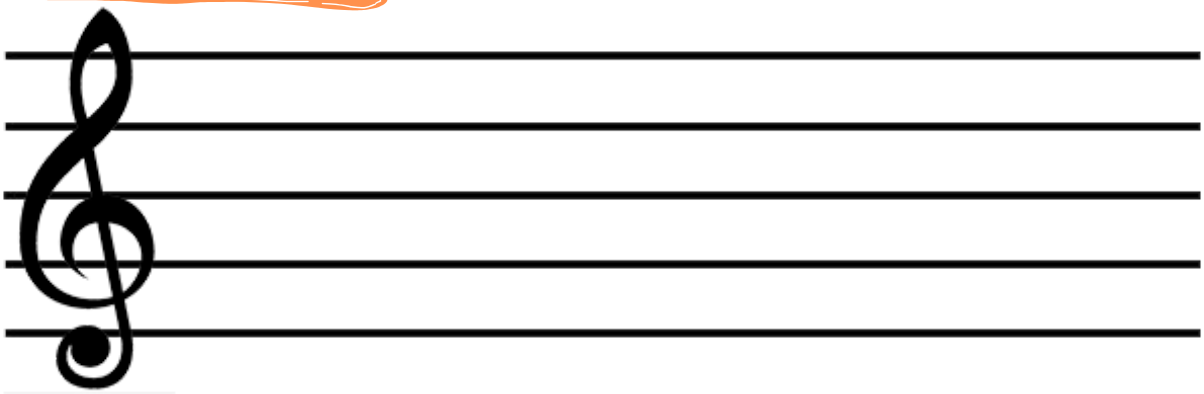

SECOND MEASURE

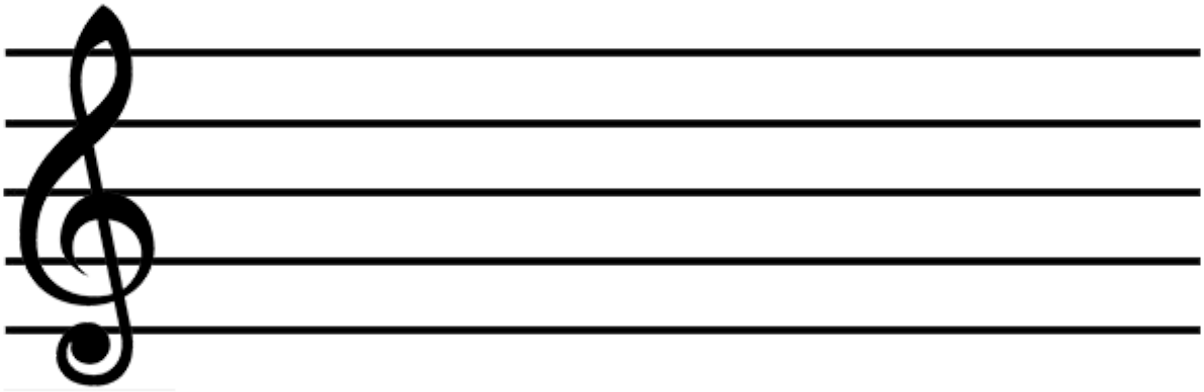

COLOR THE KEYS

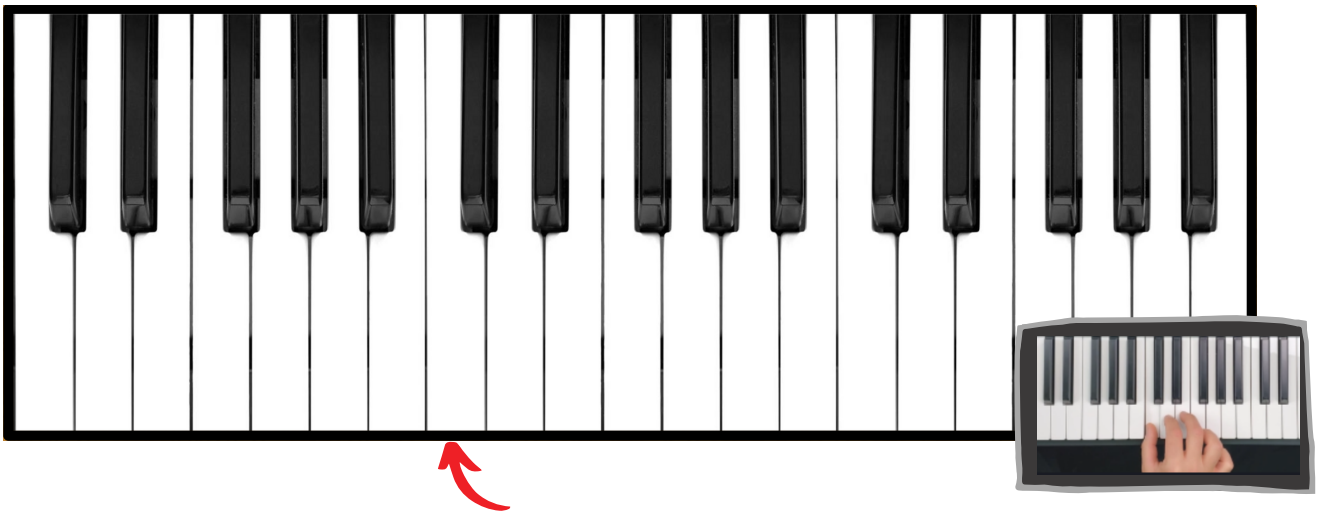

Color the keys and label the notes that are played for this piano pattern. Start at middle C.

What is this symbol called? 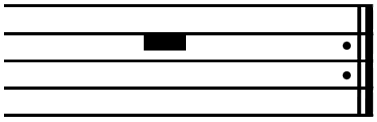

ANSWER:_____

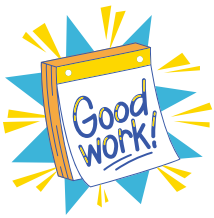

How many Quarter Notes are in the first measure of this piano pattern?

ANSWER:_____